Completa

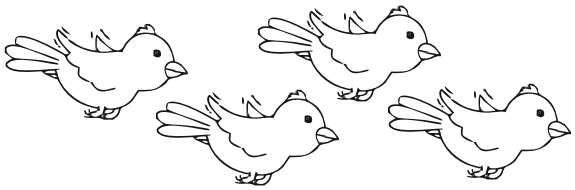

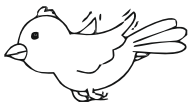

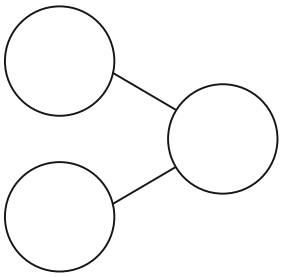

☐ + ☐ = ☐

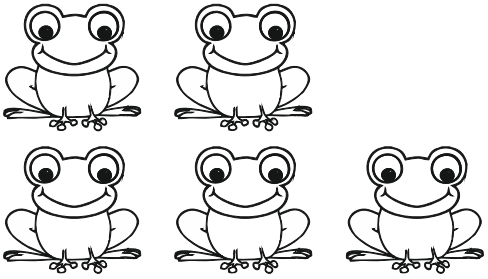

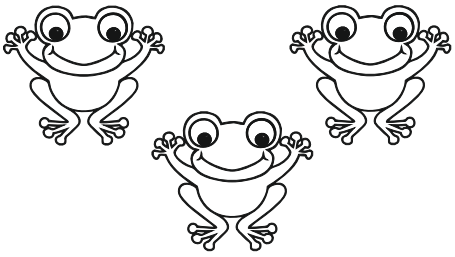

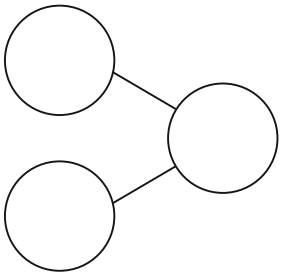

☐ + ☐ = ☐

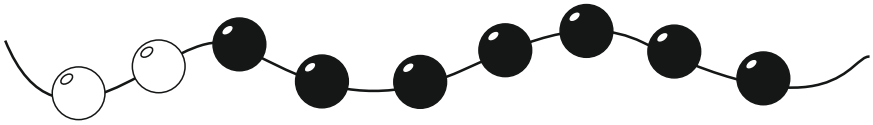

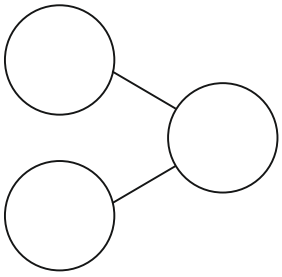

☐ + ☐ = ☐

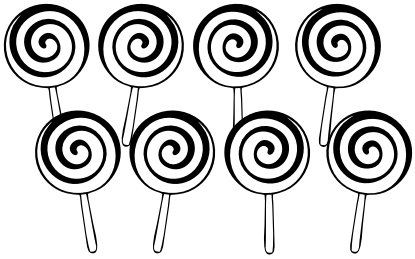

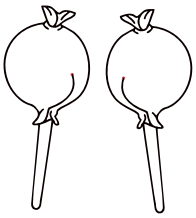

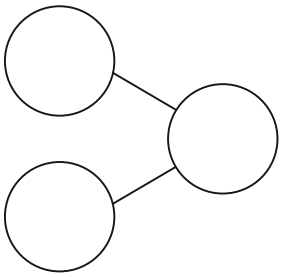

☐ + ☐ = ☐

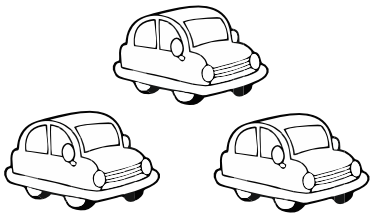

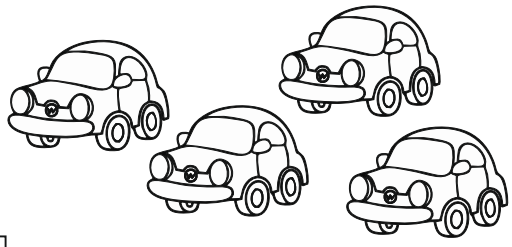

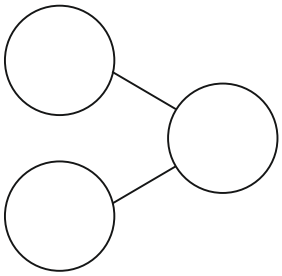

☐ + ☐ = ☐