Completa come nell’esempio.

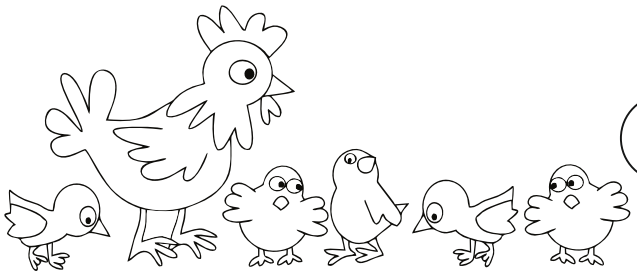

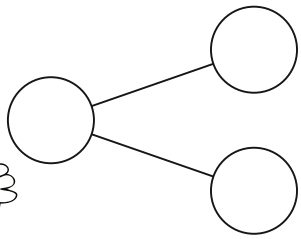

□ - □ = □

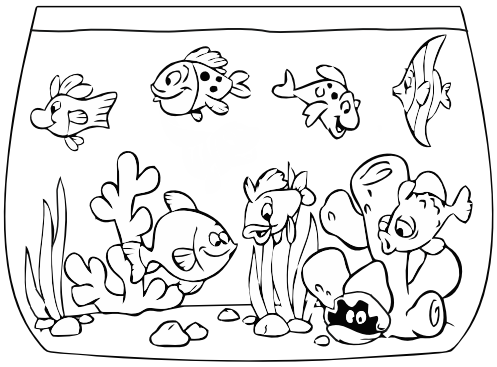

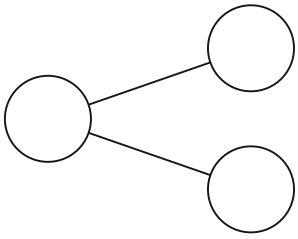

□ - □ = □

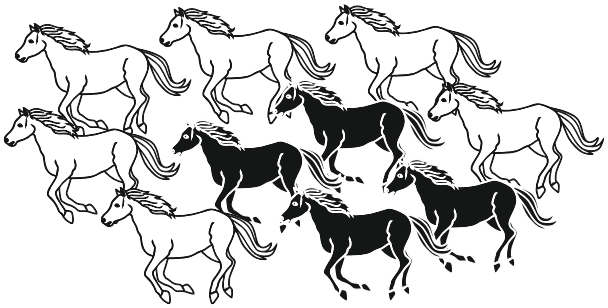

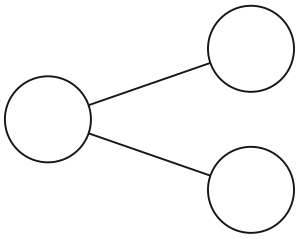

□ - □ = □

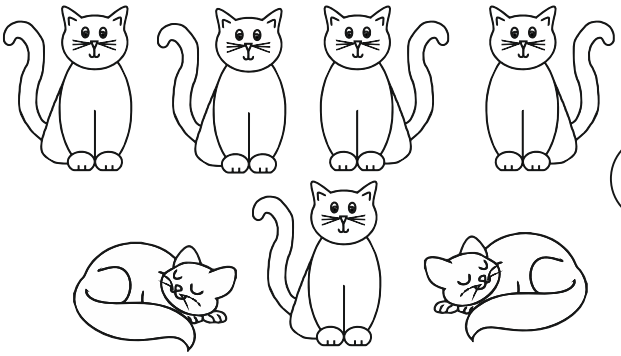

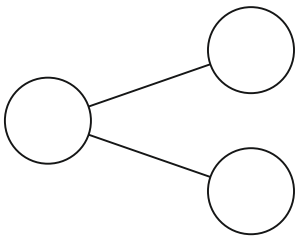

□ - □ = □

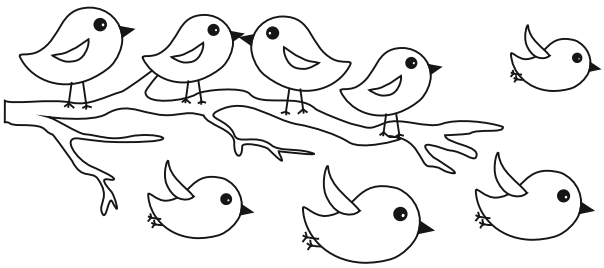

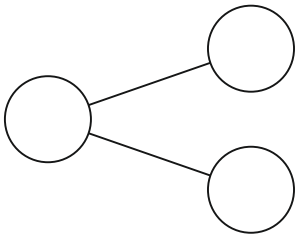

□ - □ = □