SOTTRAZIONI SULLA LINEA DEI NUMERI

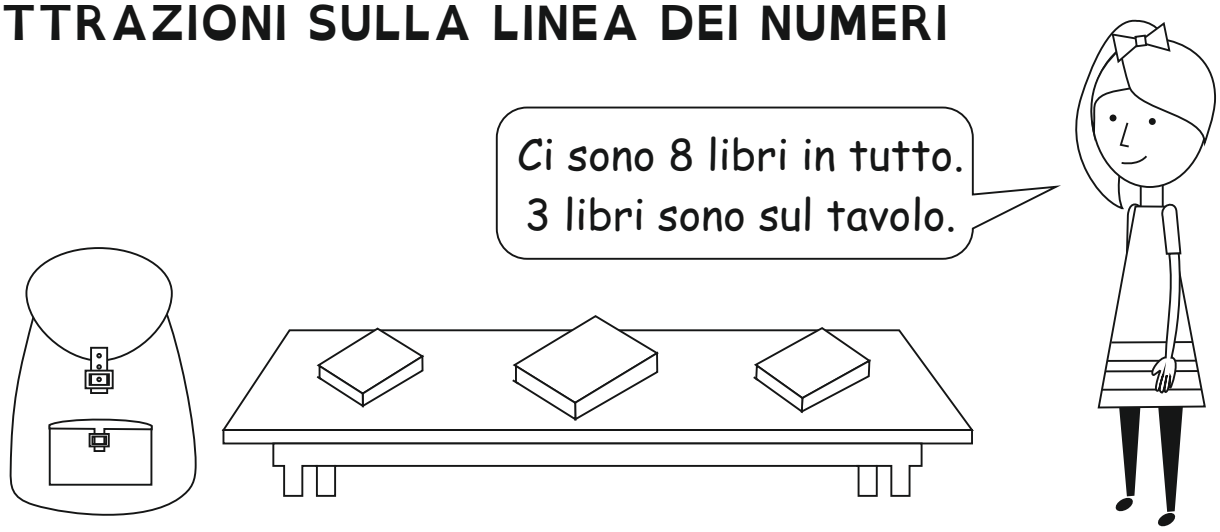

Quanti libri ci sono nello zaino?

Proviamo a rispondere usando la linea dei numeri.

8 - 3 = ?

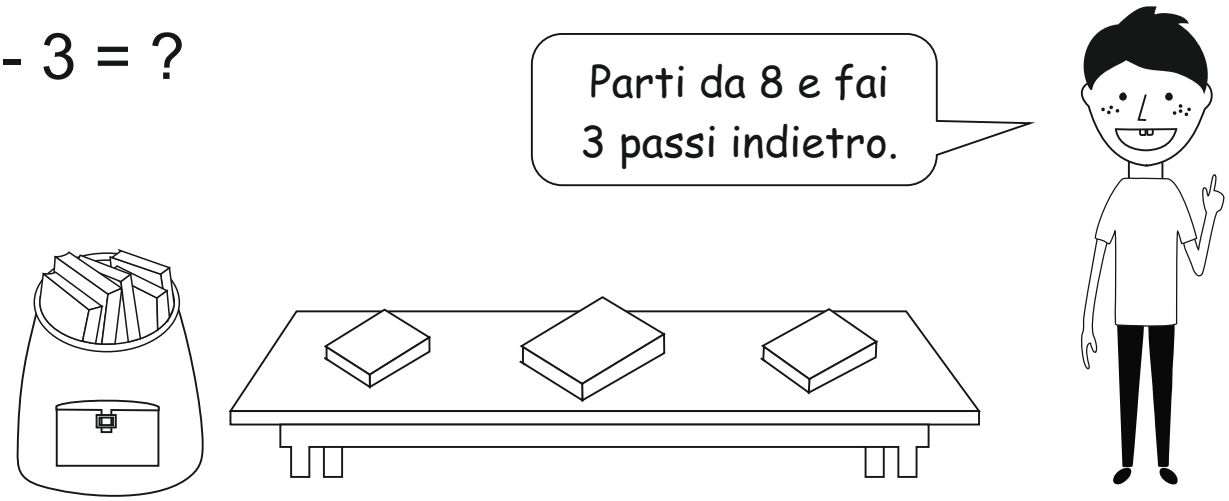

5 6 7 8

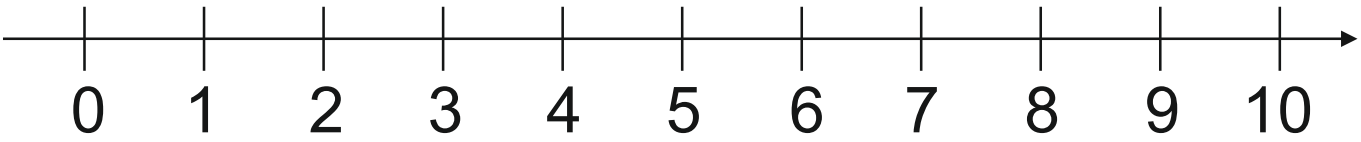

8 - 3 = ...

Ci sono .....

.....

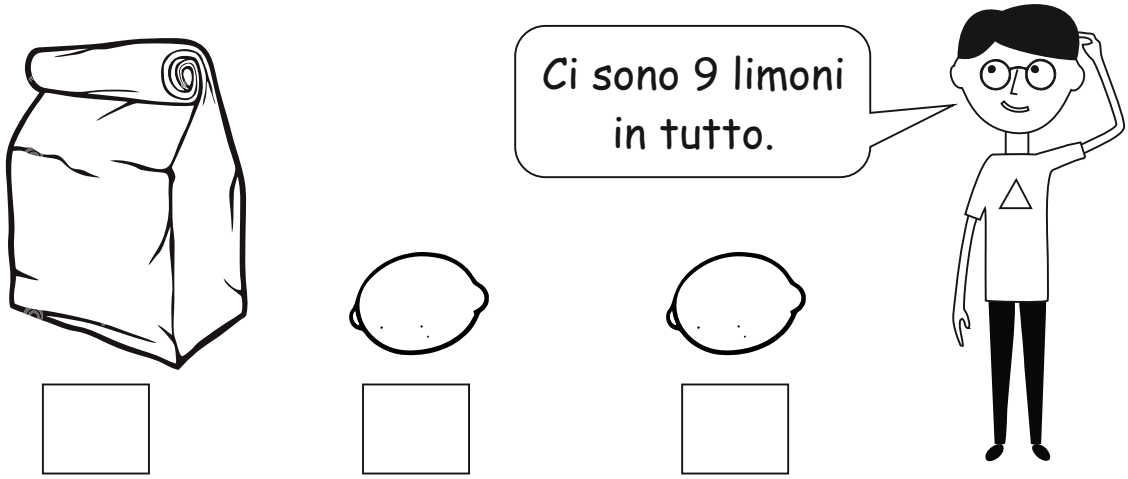
Ci sono 9 limoni in tutto.

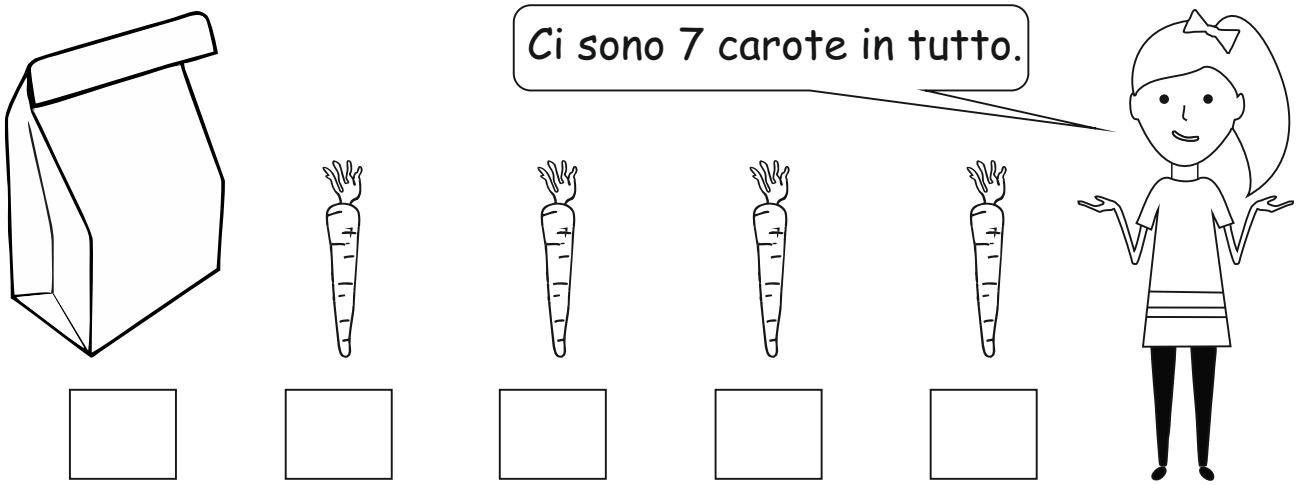
Ci sono 7 carote in tutto.

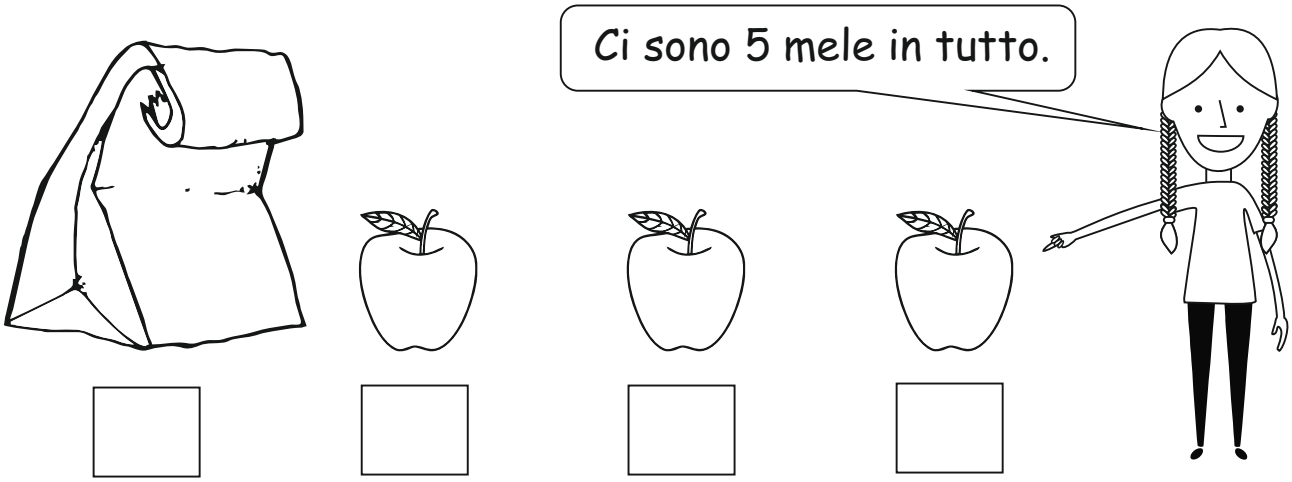
Ci sono 5 mele in tutto.

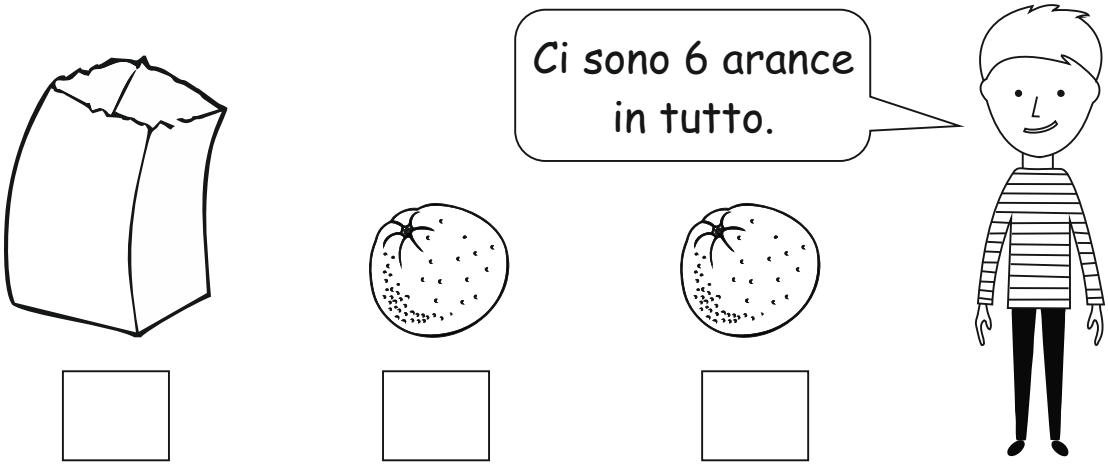
Ci sono 6 arance in tutto.