Addizionare decine e unità

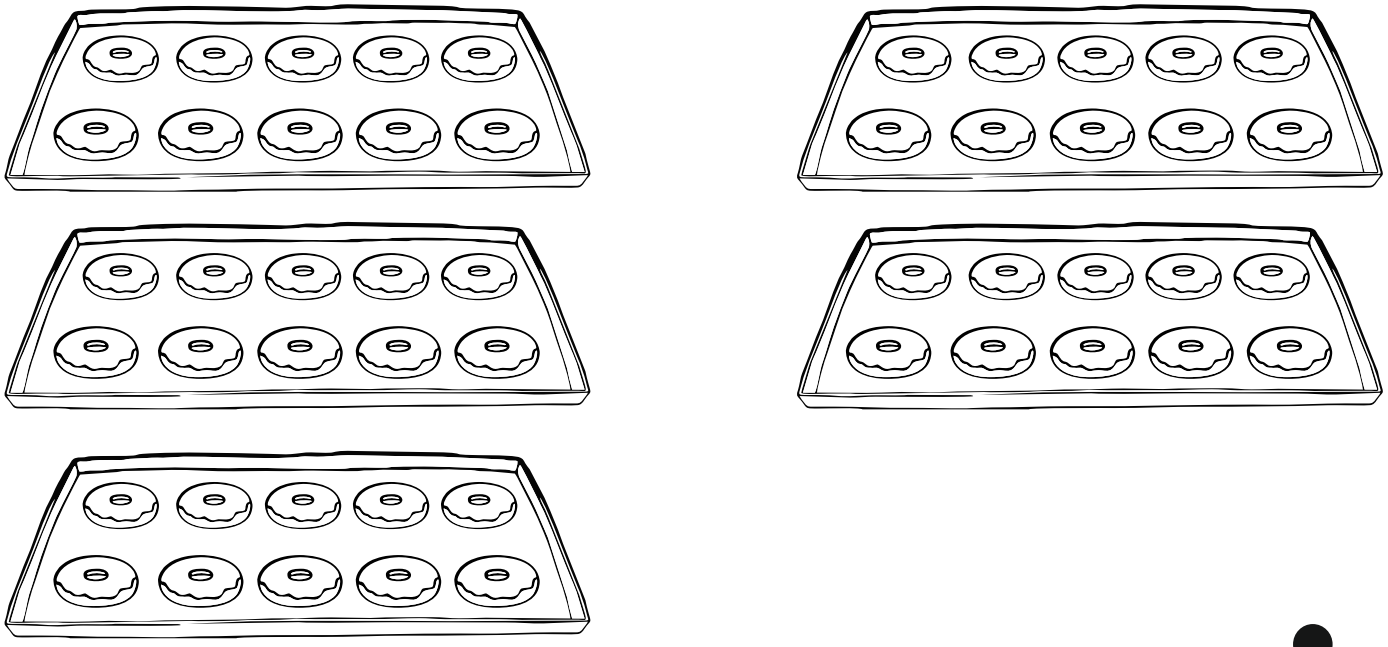

Quanti vassoi ci sono in tutto?

Quante ciambelline ci sono in tutto?

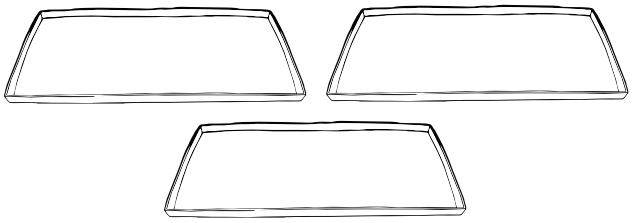

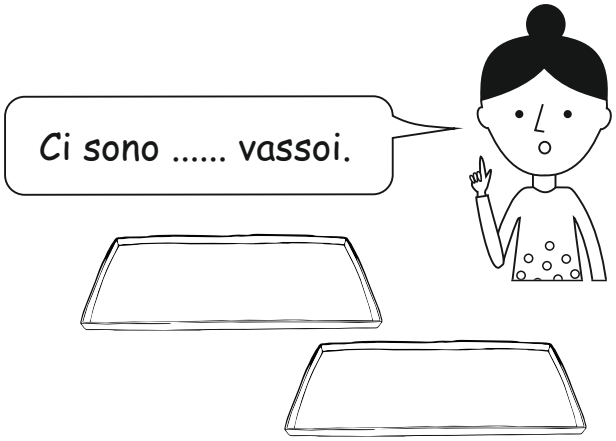

☐ + ☐ = ☐

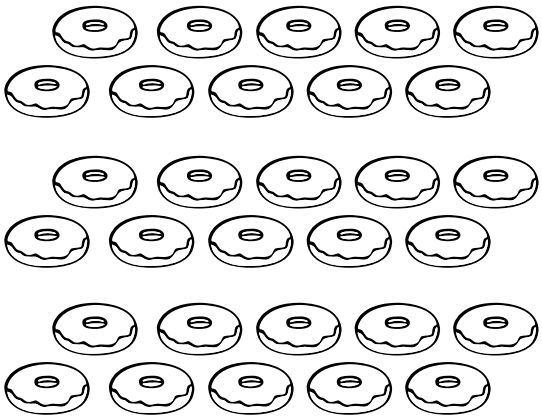

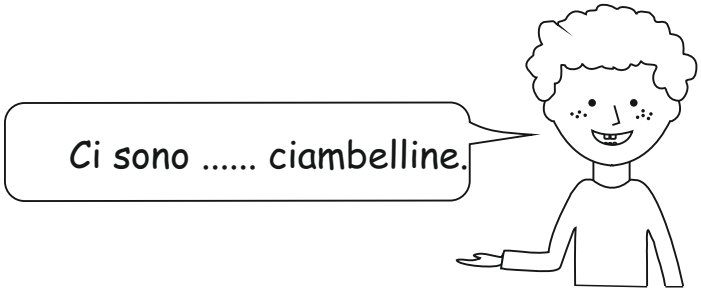

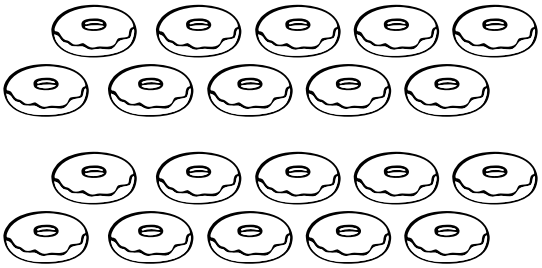

☐ + ☐ = ☐